Q1.

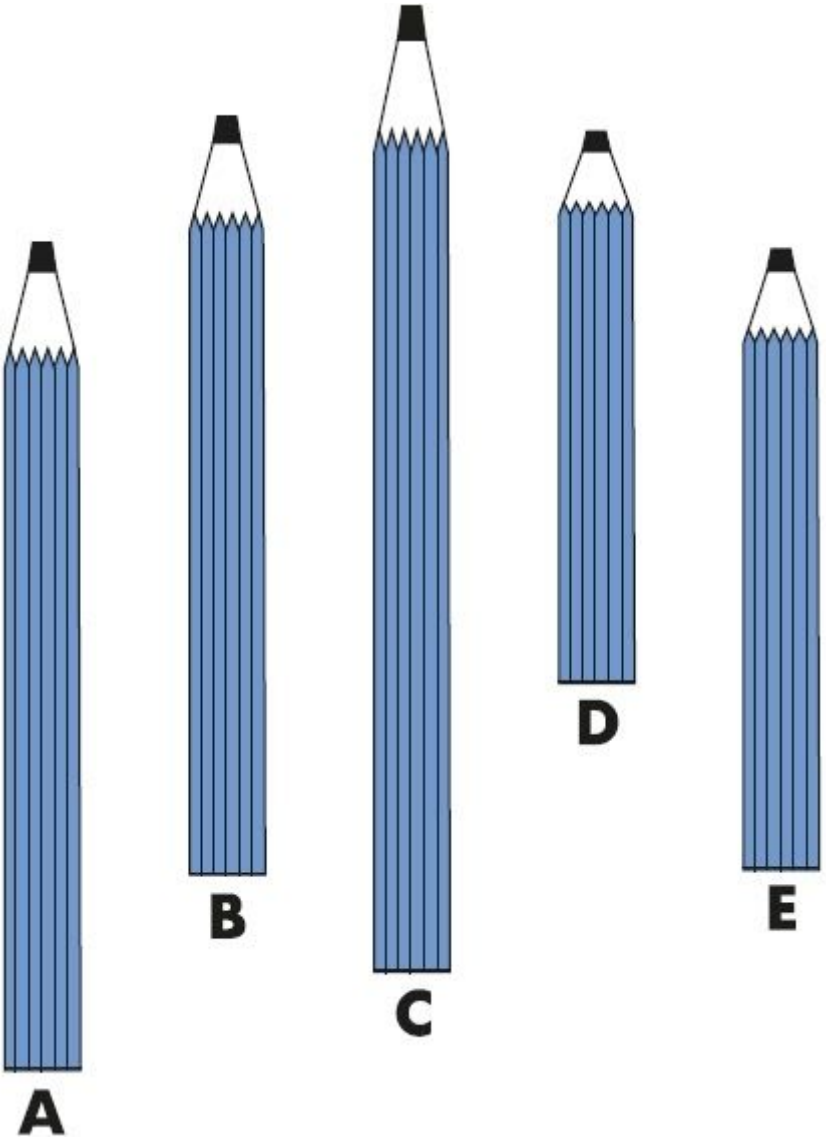

Pencil **C** is the longest pencil.

Order the rest of the pencils.

You may use a ruler.

longest				shortest
C				D

Q2.

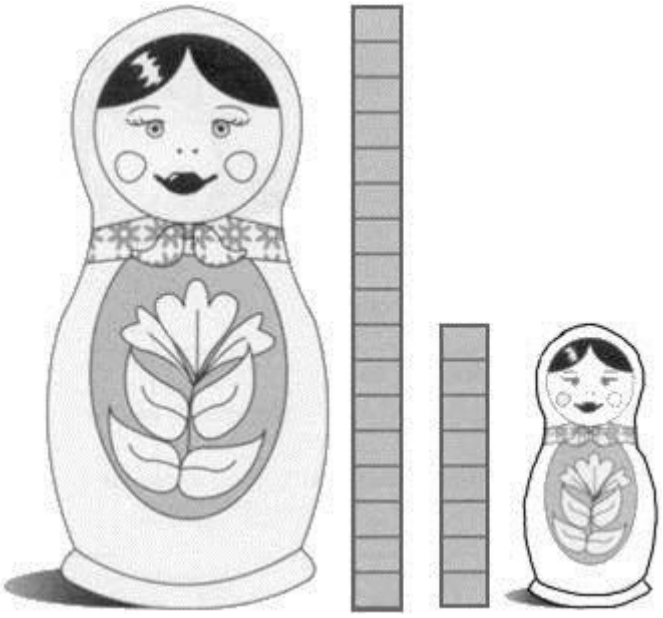

Ann measured the height of these 2 dolls in blocks.

How many blocks **taller** is the large doll?

blocks

Q3.

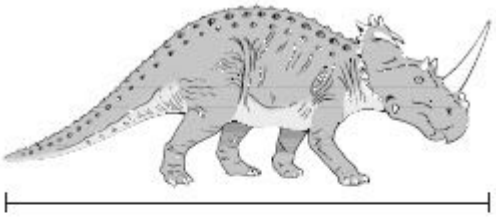

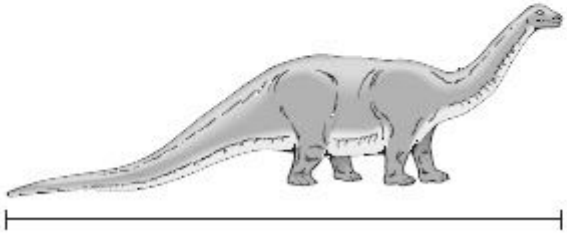

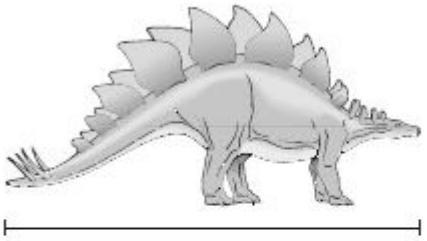

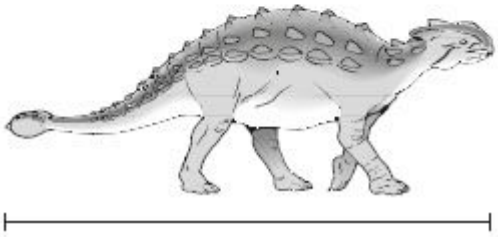

The lines show the lengths of some models.

Two of these models are the **same length**.

Use a ruler to find them.

Tick (✔) them.

Q4.

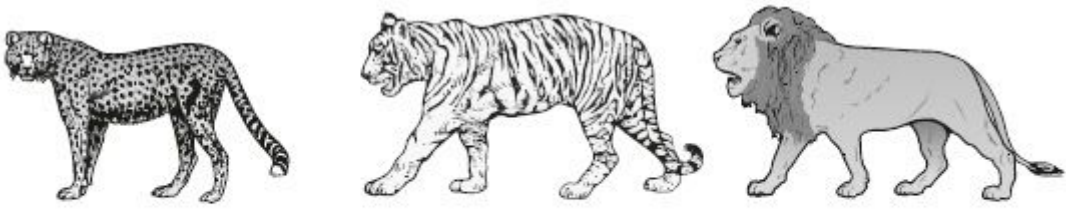

Abdul goes to the zoo.

He finds out the mass of some animals.

Cheetah	Tiger	Lion
58 kg	**94 kg**	**94 kg**

Compare the mass of the animals.

Write **<** or **>** or **=** in each box.

Cheetah's mass ☐ Tiger's mass

Tiger's mass ☐ Lion's mass

Q5.

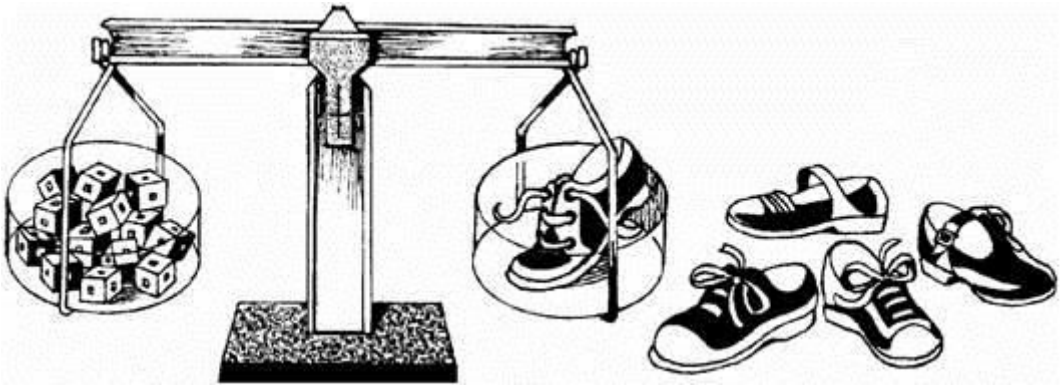

5 children used cubes to balance one of their shoes.

This table shows the number of cubes they needed.

	cubes
Roma	16
Tina	13
Gareth	18
Ali	20
Susan	15

(a) Whose shoe is heaviest?

(b) Whose shoe is two cubes lighter than Gareth's shoe?

Q6.

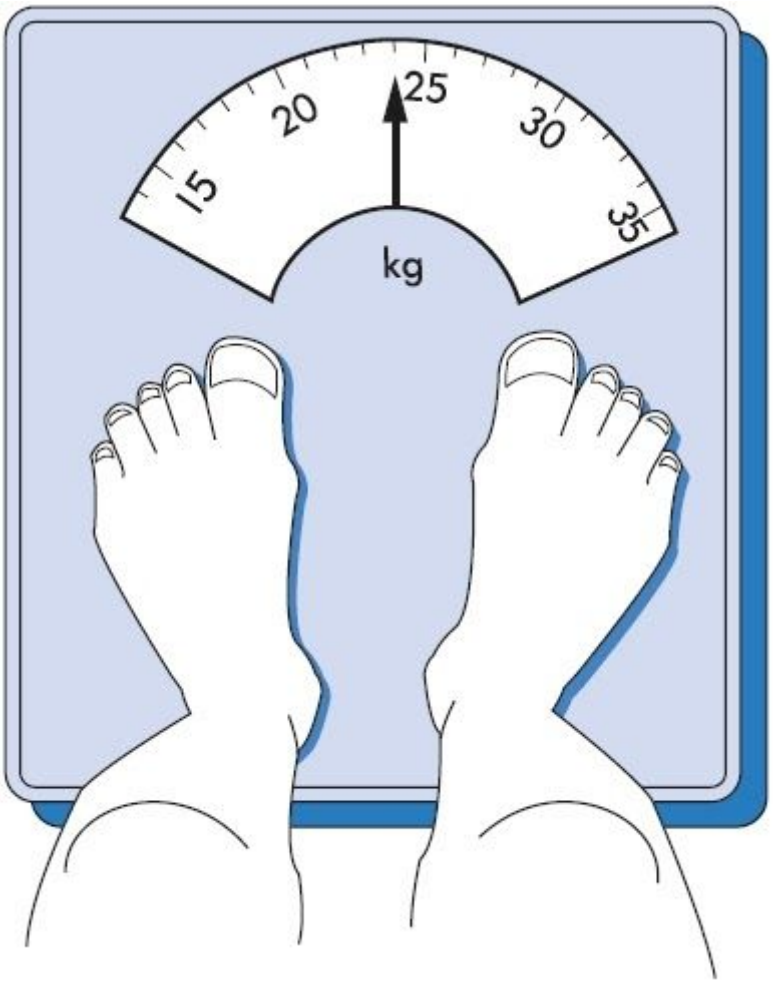

How heavy is Peter?

Peter is

kg

Q7.

There are **100g** of chocolate chips in the bag. Sita uses **25g**. Ben uses **35g**. How many grams of chocolate chips are **left** in the bag?	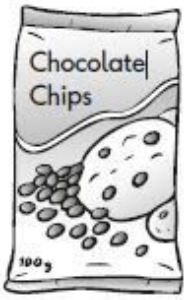

Show your working

g

Q8.

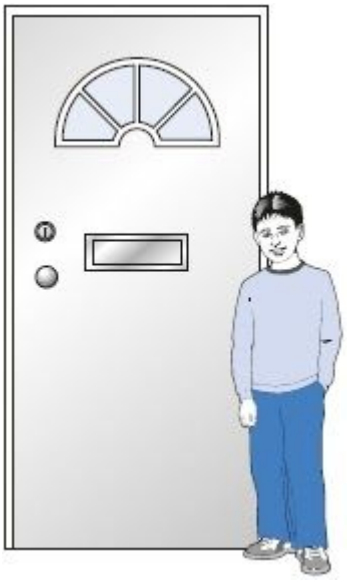

Ravi walks through the front door of his house.

Tick (✔) the height the door is most likely to be.

1 metre

2 metres

5 metres

10 metres

100 metres

Q9.

How long is a line **3cm longer** than this line?

Use a ruler.

cm

Q10.

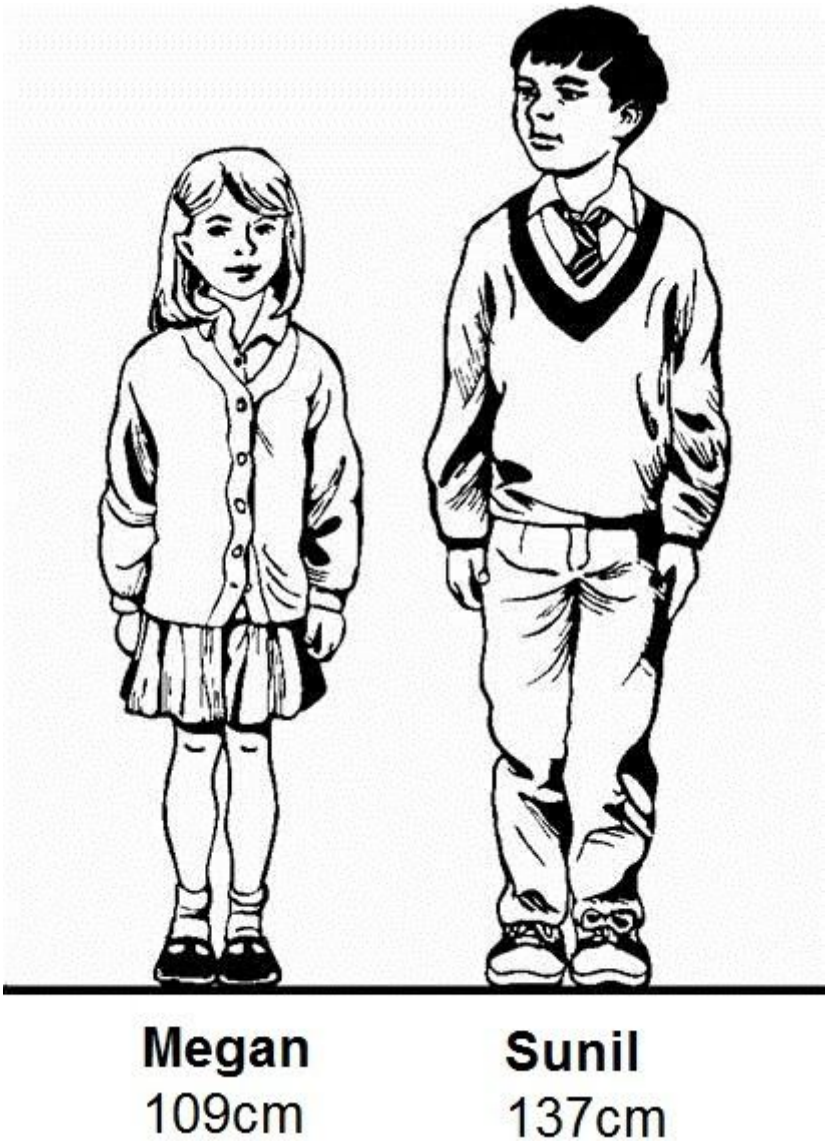

Megan is **109cm** tall.

Sunil is **137cm** tall.

How much taller is Sunil than Megan?

© Val Biro BBC Parents Guide, Sir PLC online testing/ marketing

cm

Q11.

Ravi has a kitten.

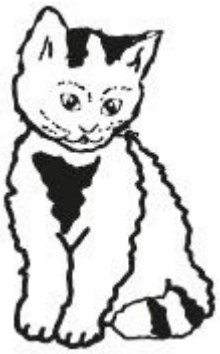

The scale shows the weight of the kitten.

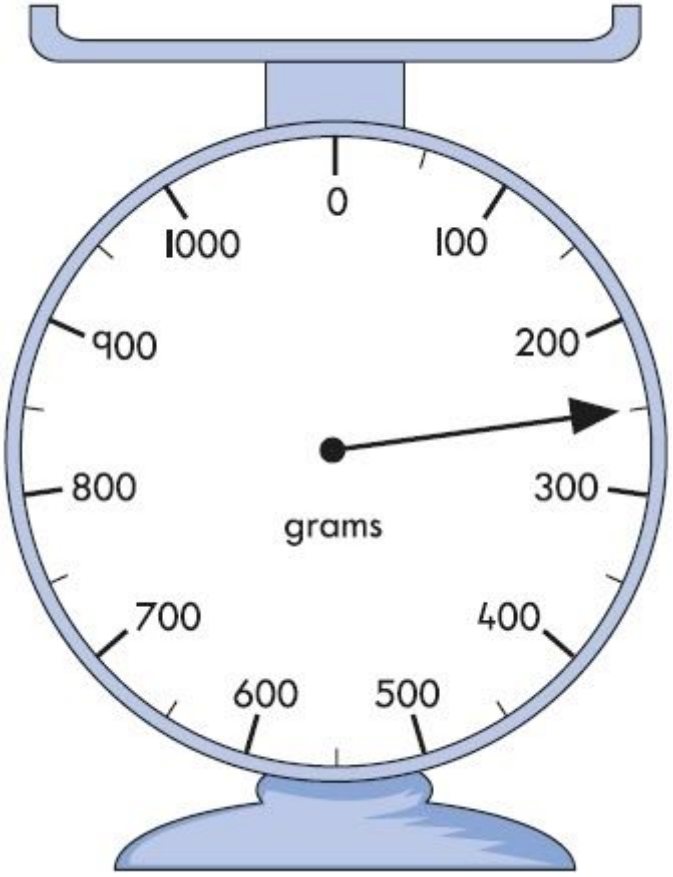

How much does the kitten weigh?

grams

Q12.

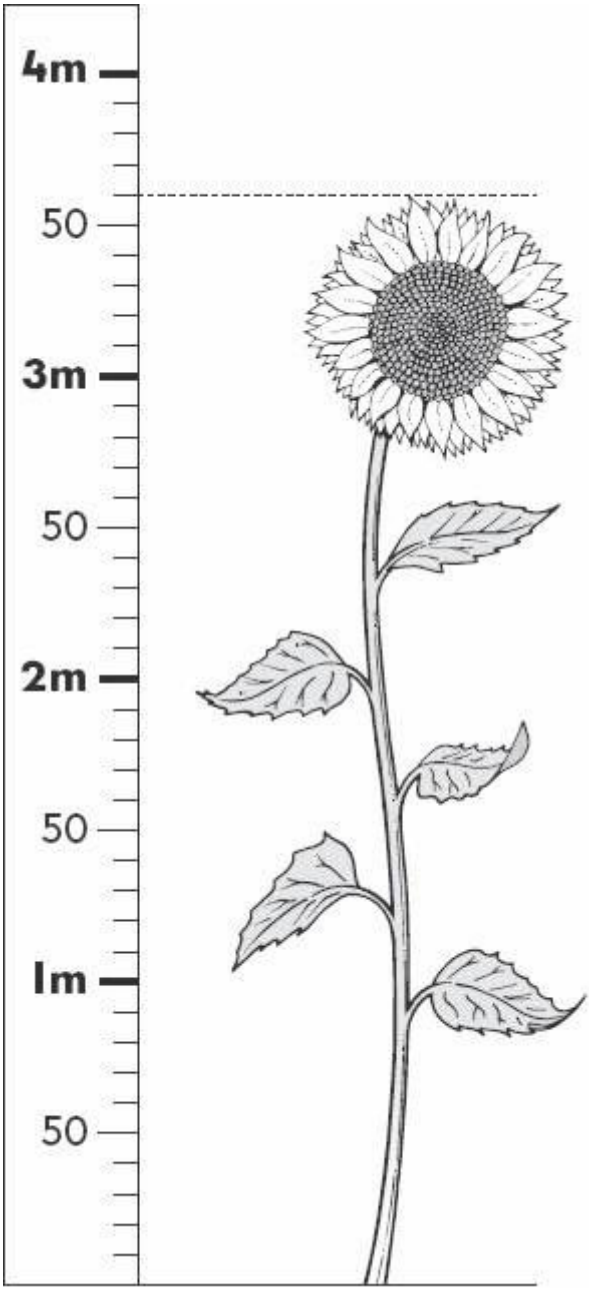

How tall is the sunflower?

m cm