Q1.

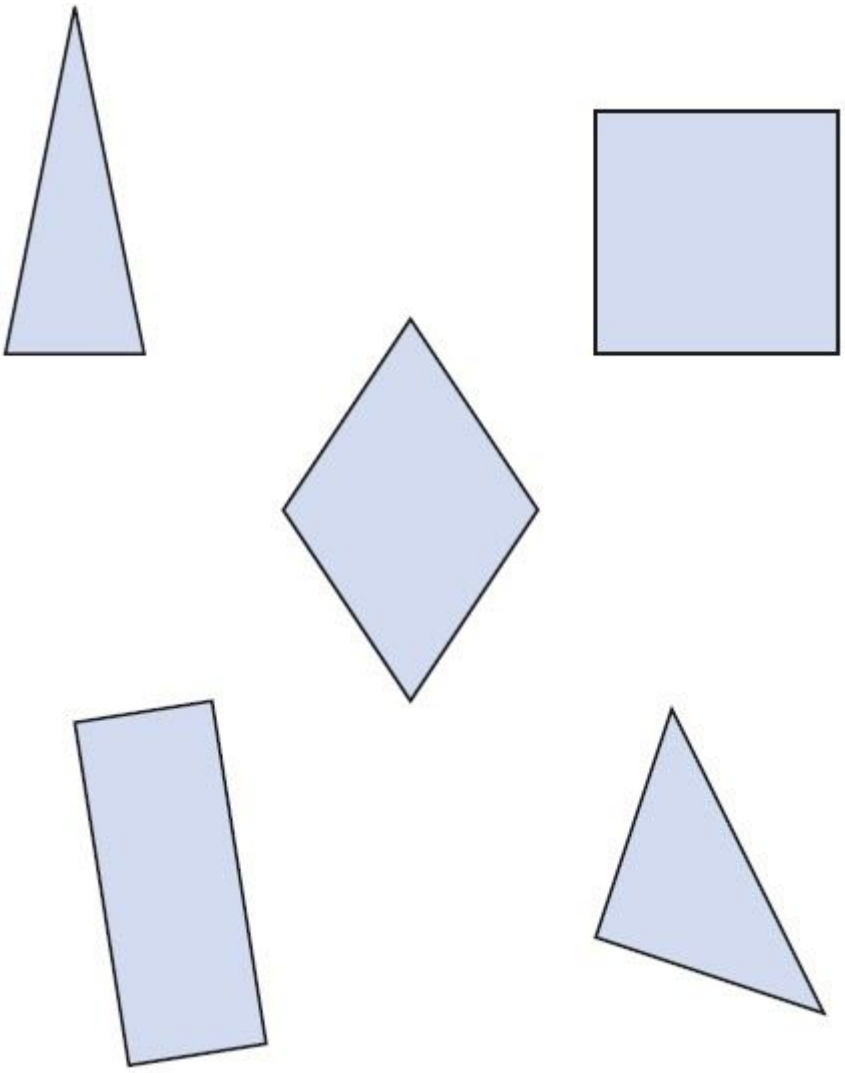

One shape has **2 long** sides and **2 short** sides.

Tick (✔) it.

Q2.

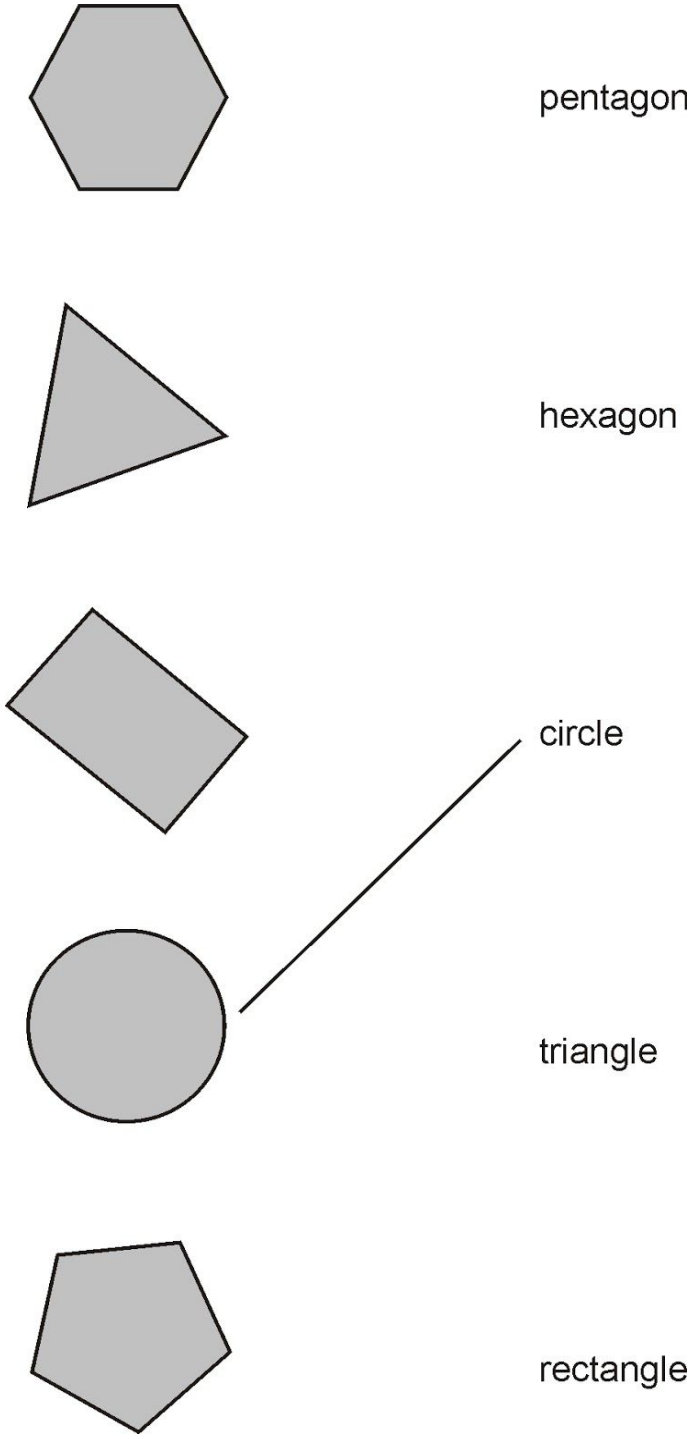

Match each shape to its name.

Q3.

Fred draws round the bottom of a cone.

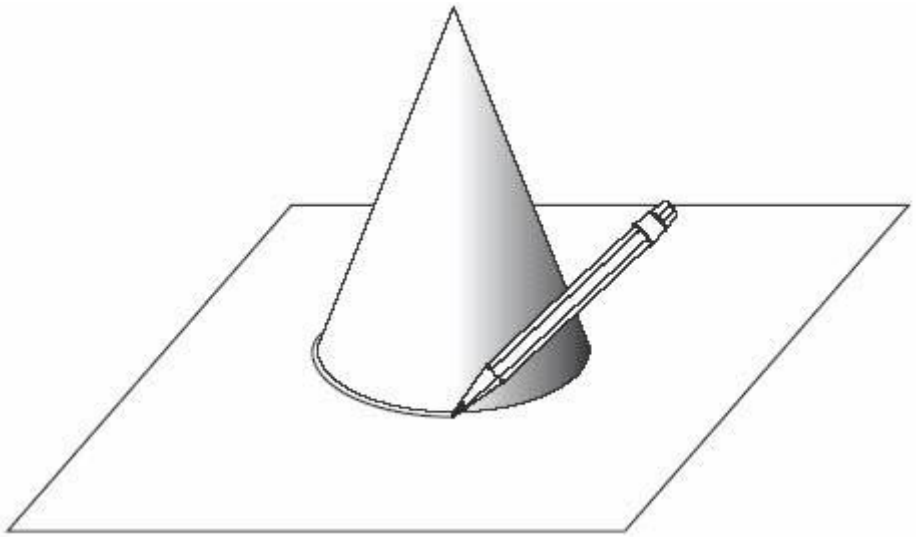

Tick (✔) the shape that Fred draws.

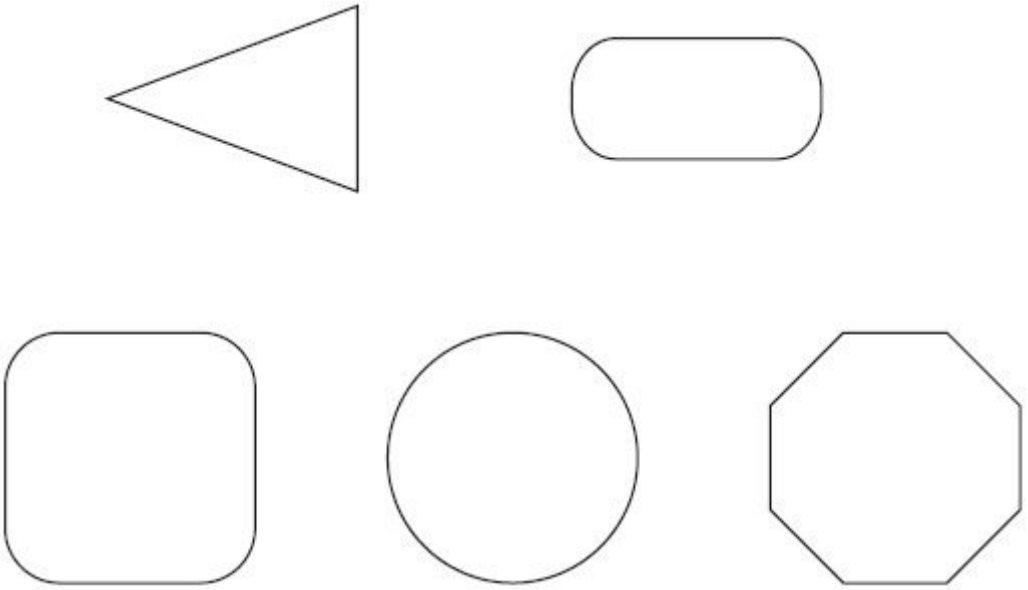

Q4.

Tick the two sentences that are correct.

	Tick **two**.
A square has sides of equal length.	
A square has curved sides.	
A square has lines of symmetry.	
A square has five sides.	

Q5.

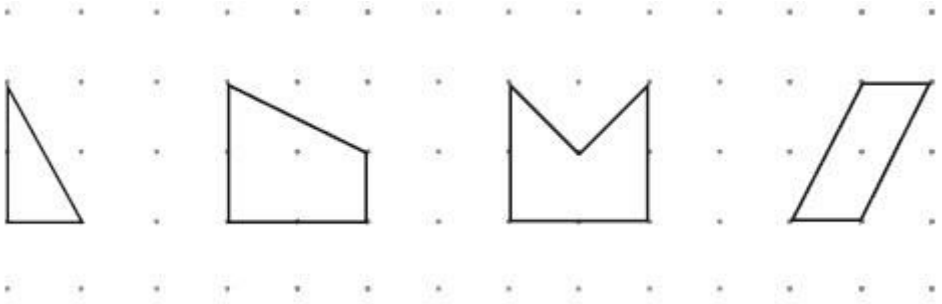

Tick the shape that has a line of symmetry.

Q6.

Match each shape to the correct description.

One is done for you.

shape	description
triangle	has 8 vertices
square	has 3 sides
octagon	has 4 right angles
circle	has no vertices

Q7.

Here is a prism.

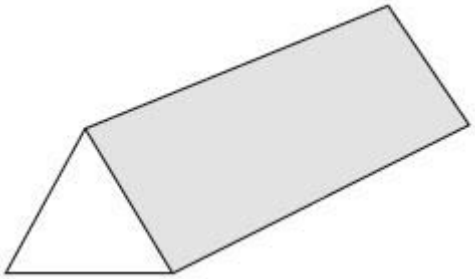

Tick **all** the shapes that are faces on this prism.

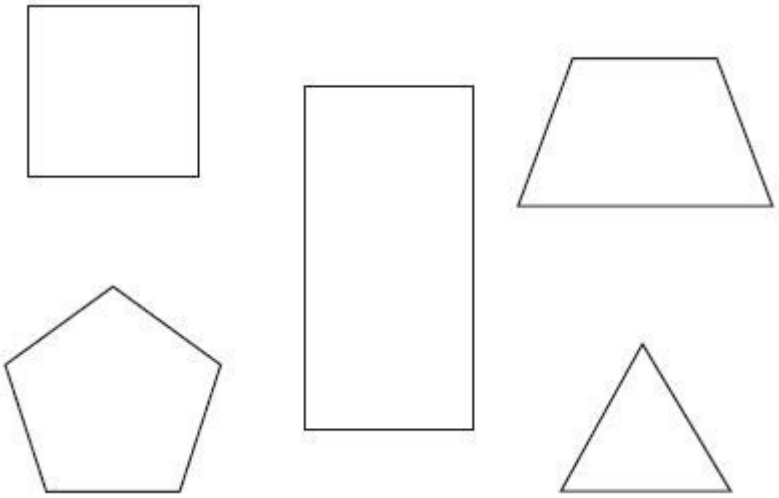

Q8.

One shape is in the **wrong** place on the sorting grid.

Draw a cross (✘) on it.

Shapes **with** a square face	Shapes **without** a square face
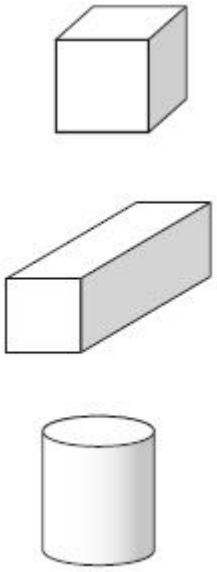	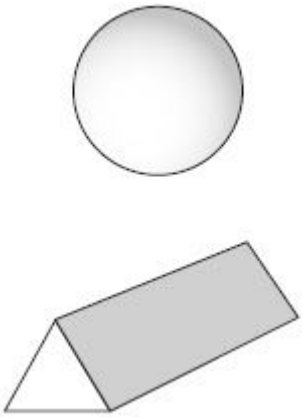

Q9.

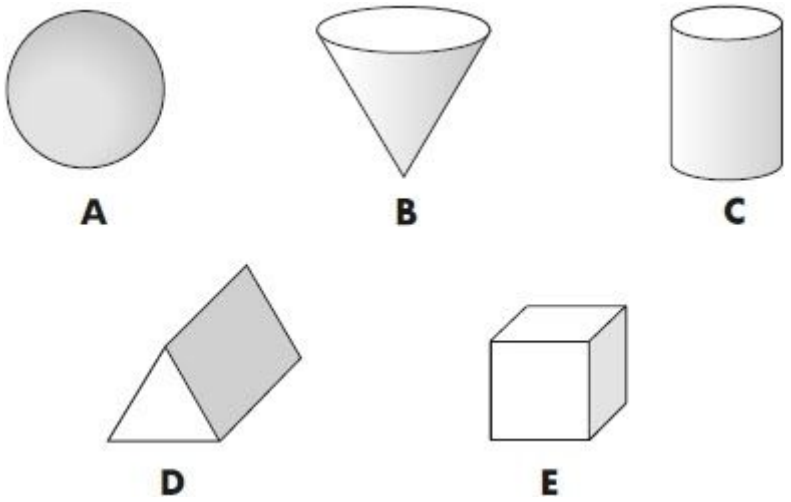

Which shape has exactly **5** faces?

Write the letter.

Q10.

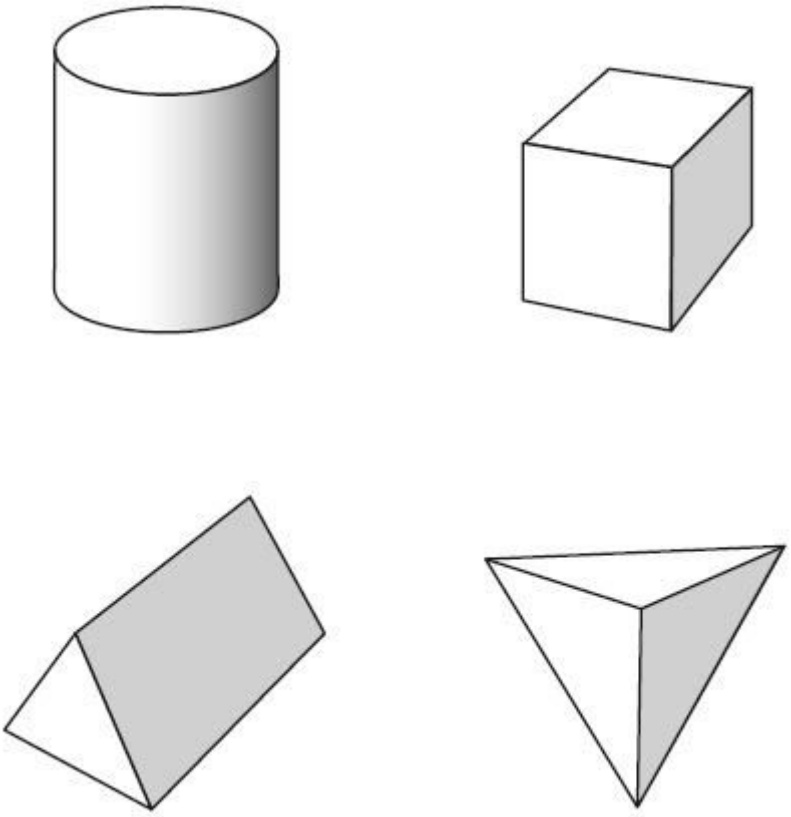

Two shapes have **more than 8** edges.

Tick them.

Q11.

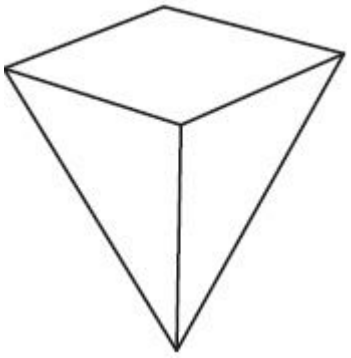

How many vertices does a square-based pyramid have?

vertices