Maths Day 2

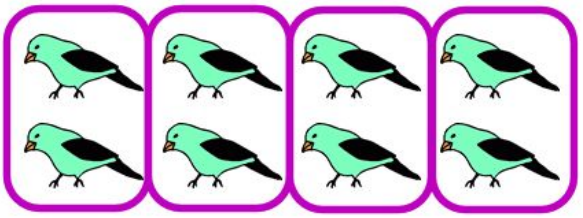

____ groups
Each group has __ birds.

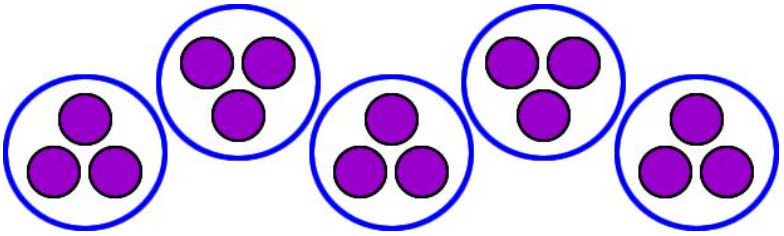

____ groups
Each group has __ circles.

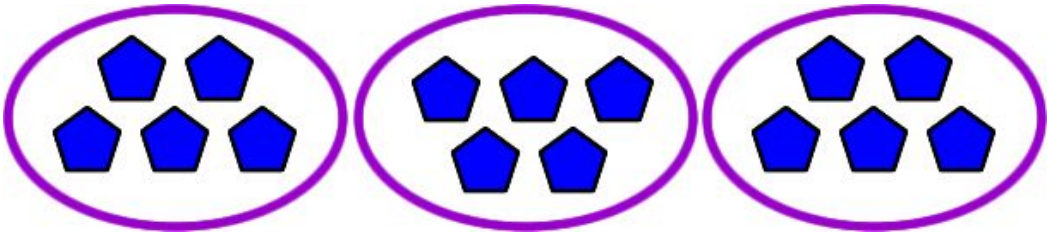

____ groups
Each group has __ pentagons.

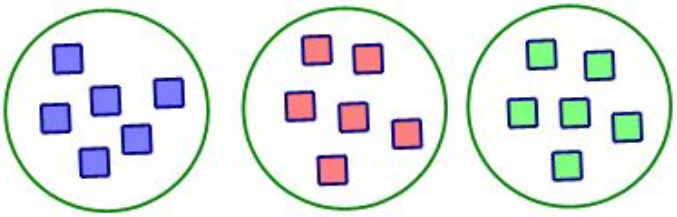

____ groups
Each group has __ squares.